Pythagorean Theorem Math Drills Worksheet

A. Find the hypotenuse in the given right triangles.

1) 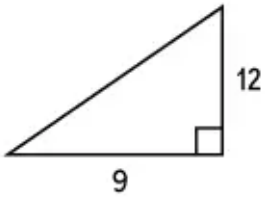

2) 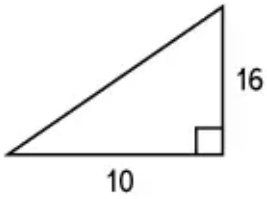

3) 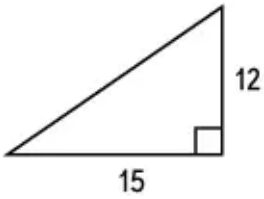

4) 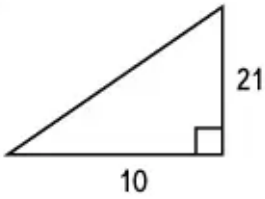

5) 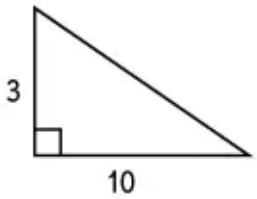

6) 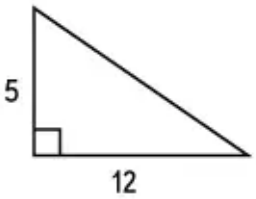

7) 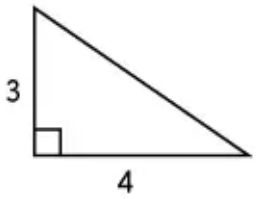

8) 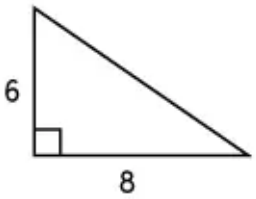

B. Find the unknown leg in the given right triangles.

1) 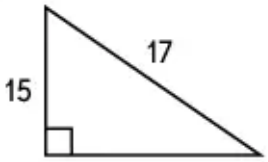

2) 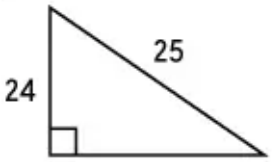

3) 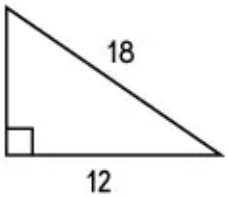

4) 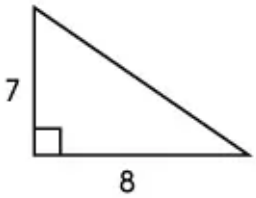

5) 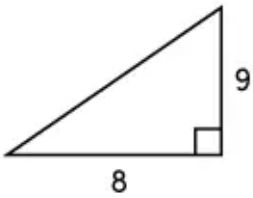

6) 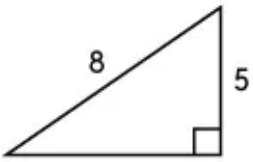

7) 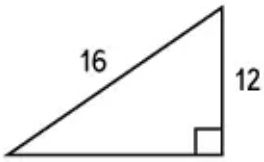

8) 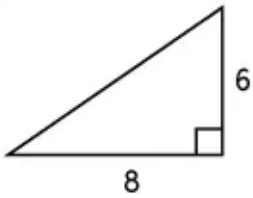