Pythagorean Theorem Missing Side Worksheet

Pythagorean Theorem (A)

Name: _____ Date: _____

Calculate the missing side measurement using $a^2 + b^2 = c^2$.

1.

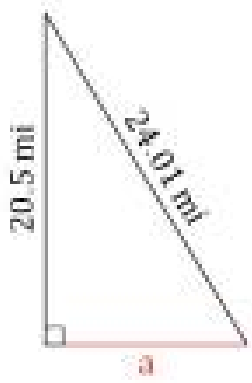

2.

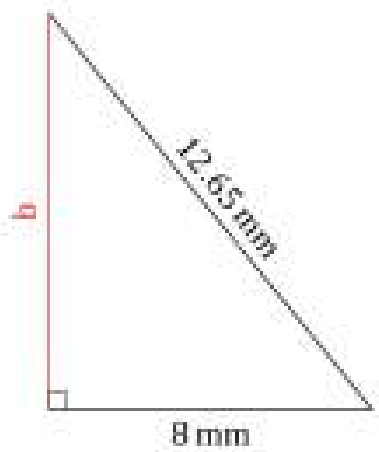

3.

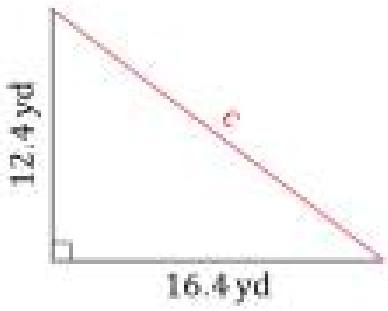

4.

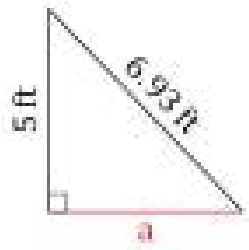

5.

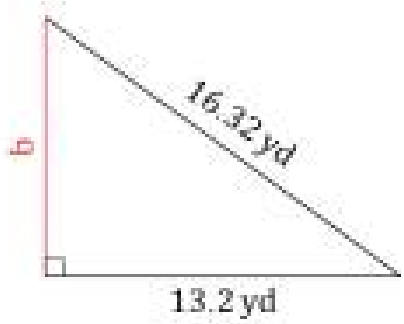

6.

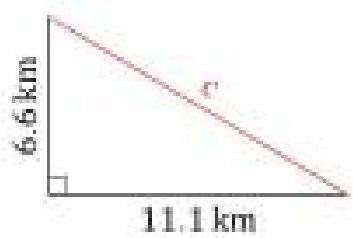