Comparing Unit Fractions Worksheet

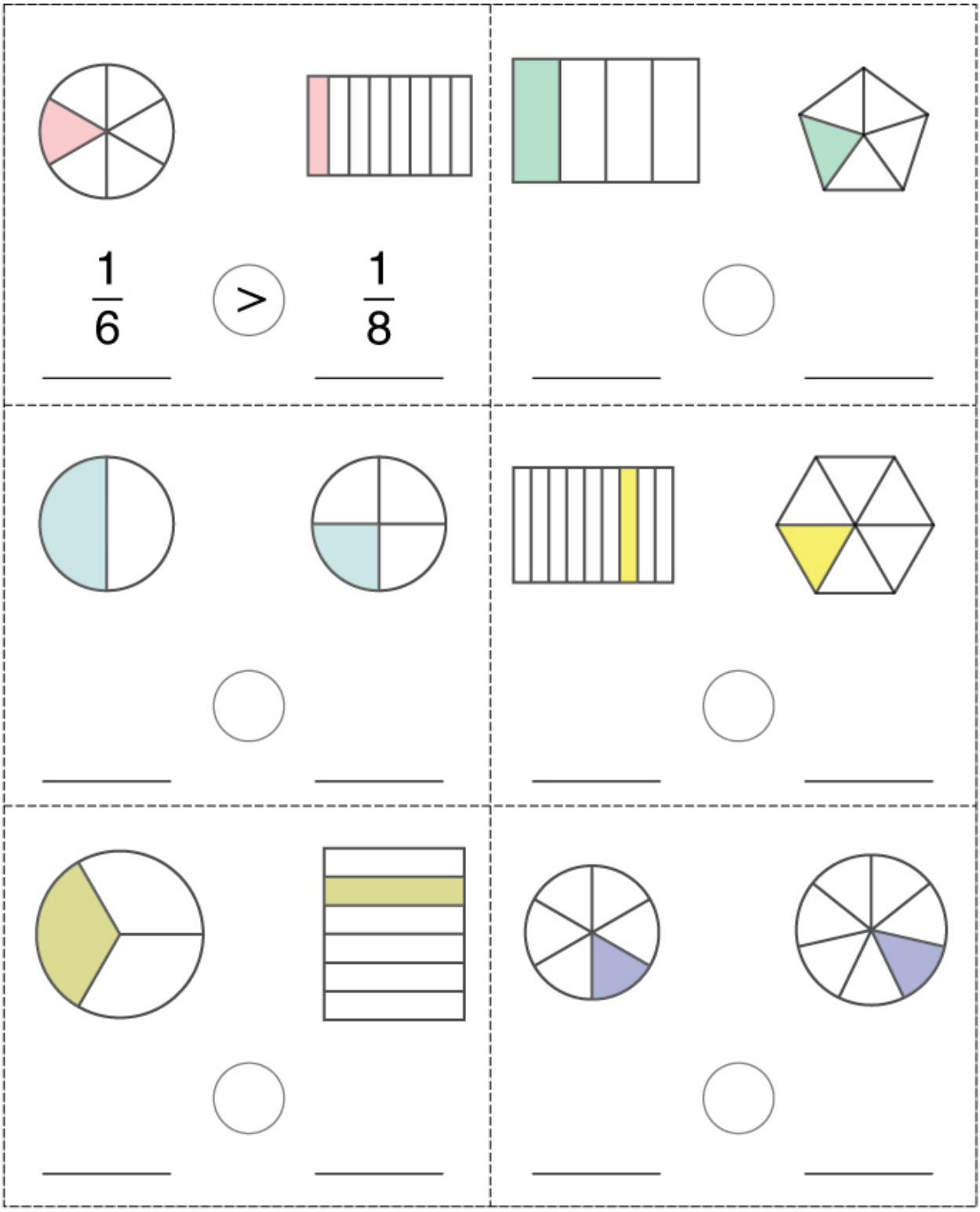

Write the fraction corresponding to each shaded part and compare using <, >, or =.