Reading a Tape Measure Worksheet

NAME: _____ DATE: _____

Measure the lenght of each bar and write in centimeters

1 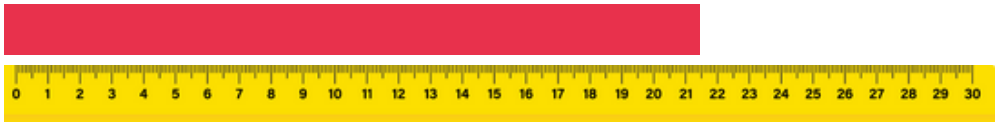 _____

2 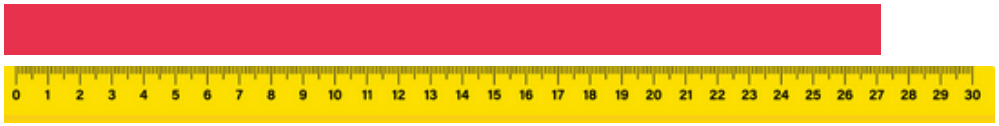 _____

3 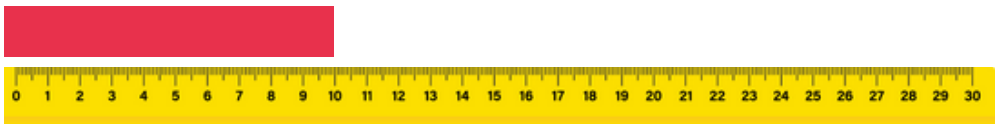 _____

4 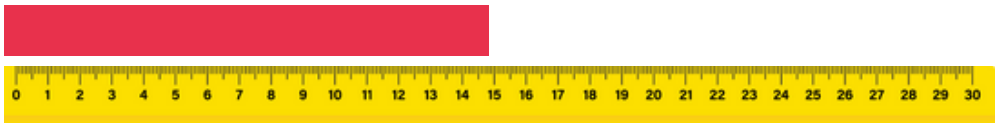 _____

5 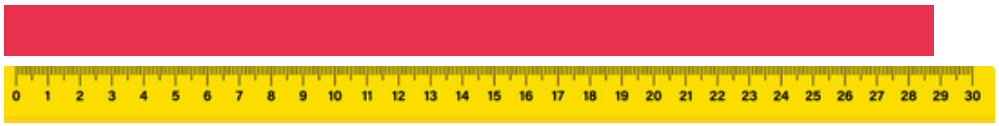 _____

6 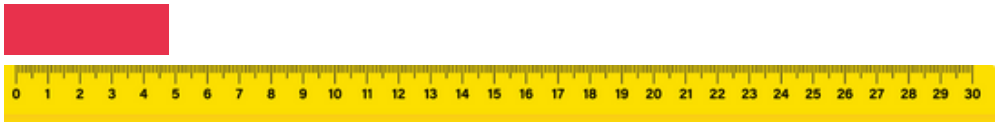 _____

7 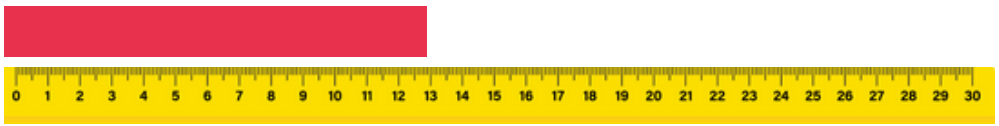 _____